Museu Mineiro	Ensino Básico – 2º Ano
	Ficha de Trilobites

Nome:_____

Data:_____

Os primeiros vestígios de vida no planeta Terra apareceram no mar – Era Paleozóica.

As trilobites eram animais marinhos de diferentes tamanhos. Apresentam o corpo dividido em: céfalo, tórax e pigídio.

Longitudinalmente diferencia-se em 3 lobos – daí o nome de trilobite.

1. Completa os espaços brancos com as palavras corretas.

a) Um dos primeiros vestígios de vida que surgiu no planeta Terra foi_____ (Trilobite / Dinossauro).

b) As trilobites viviam n___ _____ (Mar/ Terra).

c) O seu corpo era dividido em _____ lobos (4 / 3).

d) As trilobites são parecidas com _____ e _____ (lagosta e caranguejo) / (caracol e girafa).

2.

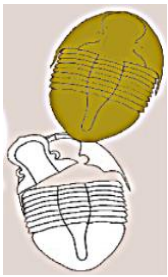

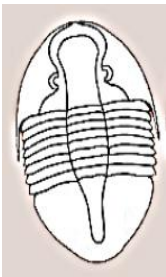

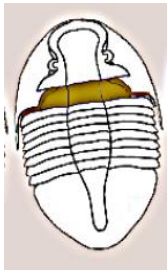

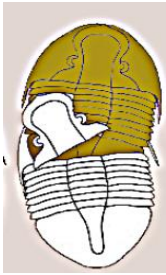

Ordena as fases da mudança da Carapaça de Trilobite.

3.

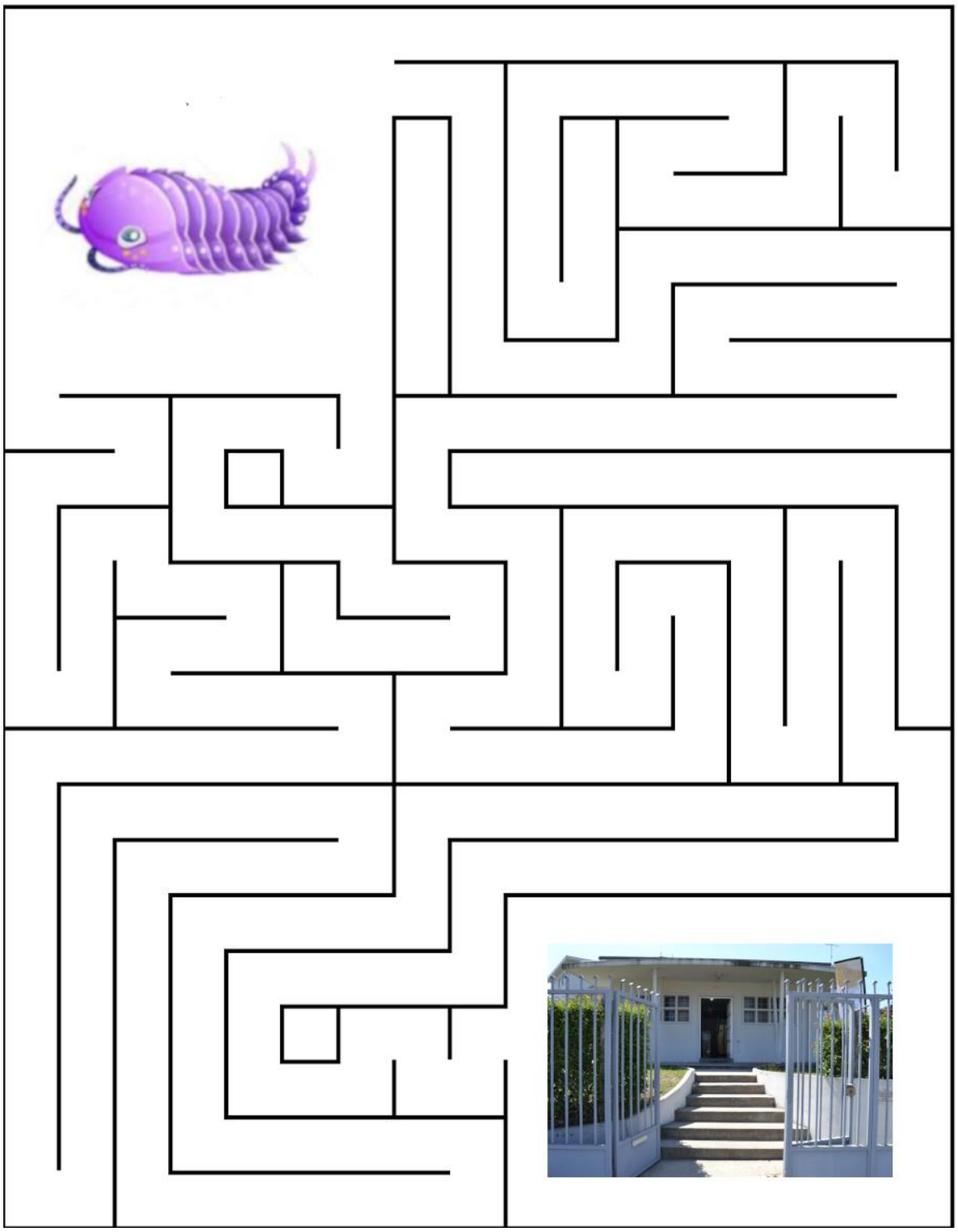

Ajuda a trilobite a chegar ao Museu Mineiro.

4. Resolve :

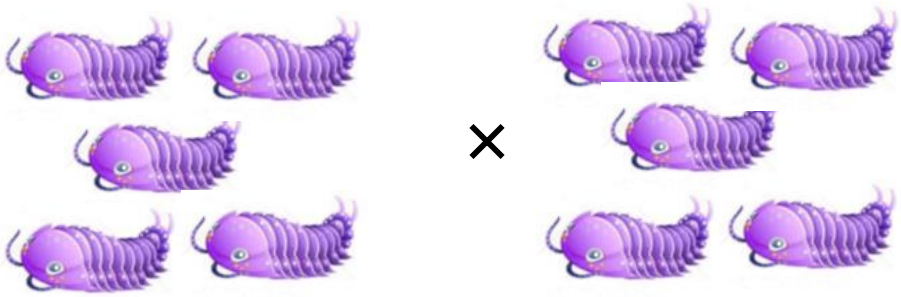	
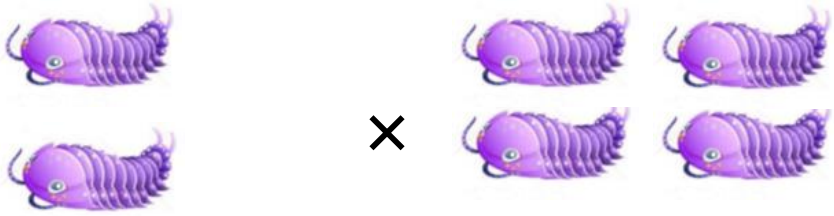	
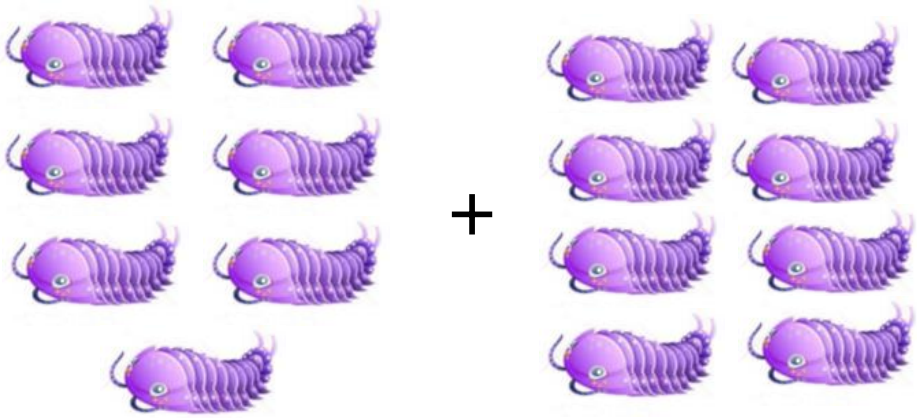	
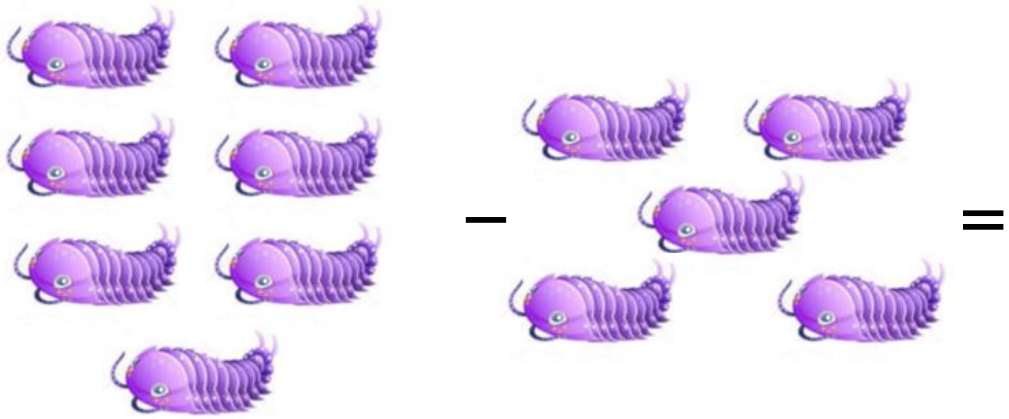	

5.

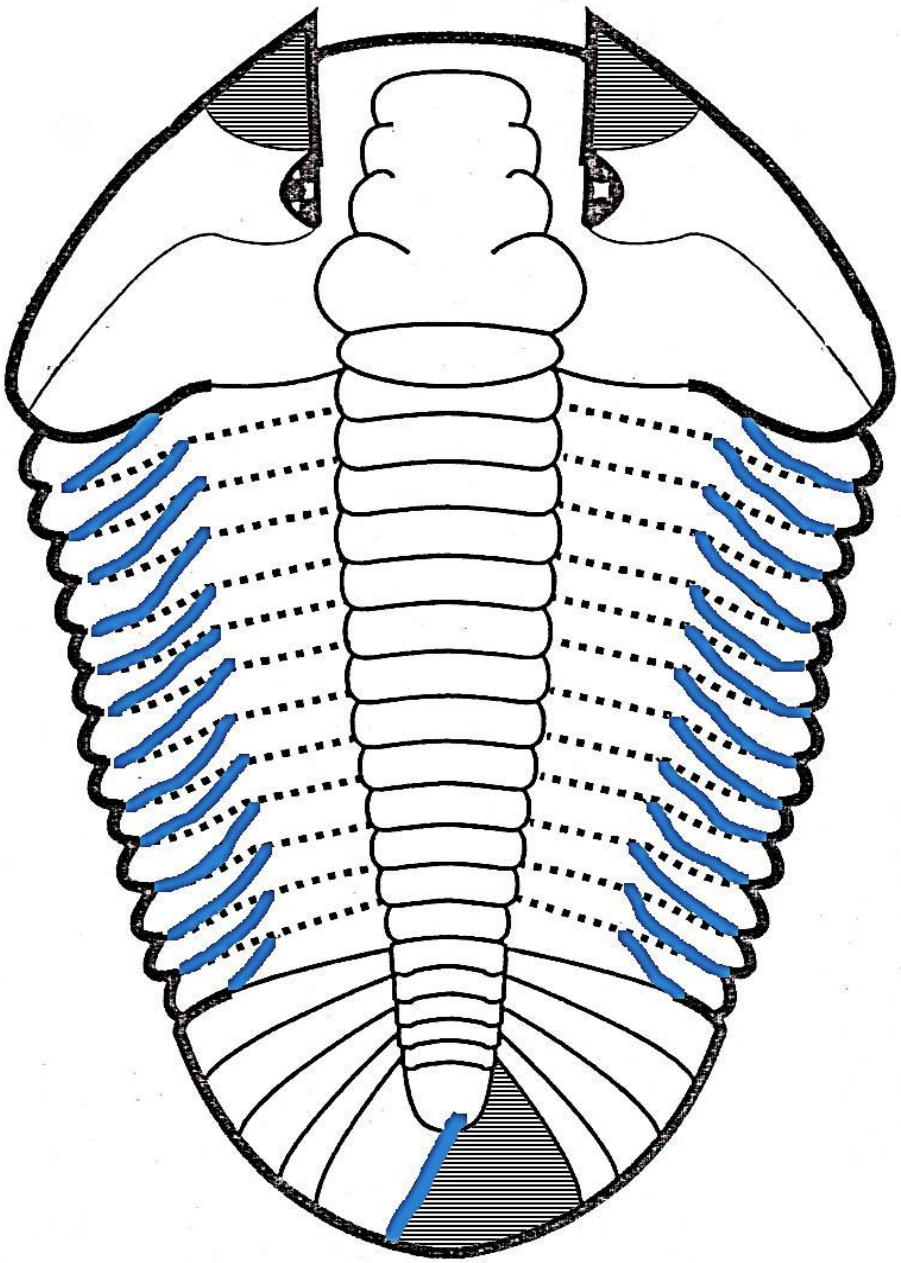

Corta as linhas pretas mais escuras e as azuis e cola as zonas sombreadas para formar uma trilobite.

BOM TRABALHO!